HORMISDALLEN SCHOOLS
RECESS PACKAGE, 2020
PRIMARY FIVE

P.5 ENGLISH SET 2

In questions 1 to 5, fill the blank spaces with the correct form of the word in brackets.

1. This is our school and we _____ proud of it. (be)
2. Waiswa's shirt was _____ during the fight. (tear)
3. I know that _____ is not inability. (disable)
4. Rebecca spoke _____ at her party. (nice)
5. Independence is always celebrated _____. (annual)

In questions 6 to 15 fill the blank spaces with the correct word or group of words.

6. Musa's _____ took place in his home village last Saturday. (marry)
7. Nantale decided to go to Kisumu _____ train.
8. To _____ did you give the money?
9. It is unfortunate that the old woman believes _____ small gods.
10. Neither John _____ Peter stole the money.
11. The letter I received was written _____ ink.
12. _____ you get to the stage early, you won't catch the bus.
13. The child is suffering _____ measles.
14. Lucy is not interested _____ playing volleyball.
15. A dog barks but a snake _____.

In questions 16 to 17, write the given words in alphabetical order.

16. seed, spade, slice, soap

    _____

17. monkey, money, mother, mouth

_____

In questions 18 to 20 give one word for the underlined group of words.

18. All the pupils who did well in the exams were moved up to higher classes.

_____

19. Defiling is against the law in Uganda.

_____

20. The car has knocked a young goat.

_____

In questions 21 to 24, give the short form of the following words.

21. Saturday _____
22. Post Office _____
23. Member of Parliament _____
24. Managing Director _____

In questions 25 to 27, give the plural form of the following words.

25. Sister-in-law

_____

26. Chief

_____

27. Wheat flour

_____

In questions 28 to 30, give the opposite of the underlined words.

28. He was found guilty.

_____

29. All shops increased the prices of sugar during the Christmas season.

_____

30. The waiter who served us was kind.

_____

Sub Section II

In questions 31 to 50, re-write the sentences as instructed in the brackets without changing the meaning.

31. Nakidde played well. She was hungry. (Re-write as one sentence beginning: Although ....)

_____

32. When will you bring my book the teacher asked (Re-write and punctuate the sentence correctly ____)

_____

33. Kakungulu is not a thief. Okecho is not a thief. (Begin: Neither ___)

_____

34. When Ivan entered the hall, electricity went off. (Re-write beginning: As soon as ___)

_____

35. The flowers were cut by Namusisi. (Re-write the sentence beginning: Namusisi _____)

_____

36. This is a big tree. (Re-write beginning: What ____!)

_____

37. They can go for holidays in Nairobi. (rewrite and supply a question tag)

_____

38. The shirt is very dirty. Kalule can't wear it. (Re-write using: __ too __ to __)

_____

39. John arrived at school late. (Re-write using ___ reached ___)

_____

40. Habib is good at dancing. Habib is good and singing. (Re-write as one sentence using: both ___)

_____

_____

41. Martha is sitting for examinations. Simon is sitting for examination. (Re-write beginning: Both ___)

_____

_____

42. Adong was reading a book. Asio was playing tennis. (Re-write beginning: While ___)

_____

_____

43. The monkey saw a ripe banana. It picked it. (Re-write as one sentence using when ___)

_____

_____

44. The girls washed their dresses. They wanted to be smart. (Re-write as one sentence using: ___ so as ___)

_____

_____

45. I entered the hotel. The hotel had many seats. (Re-write as one sentence beginning: The hotel ___)

_____

_____

46. His father was the owner of the big lorry. (Re-write using: __belonged__)

_____

_____

47. If you don't read hard, you won't was pass the test. (Re-write using: Unless ___)

_____

_____

48. I travelled alone at night. It was very dark. (Re-write beginning: Although __)

_____

_____

49. There is almost no water in the pot. (Re-write the sentence using hardly)

_____

_____

50. The man is strong. He cannot lift a car. (Join the two sentences using: but)

_____

SECTION B

51. **Use your personal information to complete the bio-data form below. Use capital letters.**

Surname: _____

Other name (s) _____

Age: _____

Date of birth: _____

Tribe: _____

Nationality: _____

Best known languages (2) i) _____

ii) _____

Gender / sex: _____

District of origin: _____

Religion: _____

52. Read the poem below and in full sentences, answer the questions about.

Children! a blessing to parents
A couple without children
Will always feel
Something missing.

Children! a Godly gift to parents
When a couple gets children,
They should be grateful to God.

Children! a resource to parents
Parents benefit from children
Especially if they succeed,
In their education endeavours.

Children! I, your grandpa
Advises you, always to strive to be
A source of happiness to your parents
By being responsible, in all walks of life.
(Mukisa Paul)

Questions

1. How does a couple without children feel?
   _____
2. What kind of gift are children to parents?
   _____
3. To whom should parents be grateful?
   _____
4. When do parents benefit from children?
   _____
5. According to the poem, who is talking to children?
   _____
6. How many stanzas are in the poem?
   _____
7. Who wrote the above poem?
   _____
8. Give a word or group of words with the same meaning as;
   i) grateful _____
   ii) strive _____
9. How many lines has this poem?
   _____

53. Study the notice below and answer the questions about it in full sentences.

NOTICE! NOTICE! NOTICE!

The District Medical Officer of Mbarara District hereby informs all the residents of the district that there is going to be an immunization exercise starting on 14/10/2018 – 17/10/2018. We shall have three centres; Mbarara High School, Santa College and Ntare School.

All parents with children below five years are supposed to take their children for the exercise.

The diseases to be immunized against are; polio, tuberculosis and yellow fever. This is for all residents of the district and it is free of charge.

Joel Tugume

District Medical Officer

Questions

a) What is the notice about?

_____

b) Who is being informed in the notice?

_____

c) When is the exercise going to start?

_____

d) How long will the exercise take?

_____

e) How many centres are going to be used?

_____

f) Which children are supposed to be taken for immunization?

_____

g) How many diseases are going to be immunized against?

_____

h) How much will each parent pay to have his child immunized?

_____

i) Write one disease shown in the notice.

_____

j) Who wrote the notice?

_____

54. **The conversation below took place between Katu Philip, a P.4 pupil of Byinja mixed School and Mrs. Nwetwe a news seller.**

Complete it by writing what you think were Katu's responses.

Mrs. Ntwetwe : Welcome young man
Katu : _____, madam.
Mrs. Ntwetwe : Good morning to you.
Katu : _____, madam.
Mrs. Ntwetwe : What is your name?
Katu : _____
Mrs. Ntwetwe : Do you go to school?
Katu : _____
Mrs. Ntwetwe : Which school is that?
Katu : _____
Mrs. Ntwetwe : What do you want?
Katu : _____
Mrs. Ntwetwe : Which one do you want?
Katu : _____
Mrs. Ntwetwe : What do you want to read about?
Katu : _____
Mrs. Ntwetwe : So, you like them so much?
Katu : _____
Mrs. Ntwetwe : You can now have one free of charge.
Katu : _____
Mrs. Ntwetwe : You are welcome.

55. **Match the following animals to their young ones.**

Animal	young one
Goat	calf
Lion	pullet
Cow	kid
Bitch	piglet
Horse	kitten
Cat	calf
Pig/sow	foal
Elephant	cub
Hen	kid
Snake	puppy

a) Goat _____

b) Lion _____

c) Cow _____

d) Bitch _____

e) Horse _____

f) Pig/sow _____

g) Elephant _____

h) Hen _____

i) Snake _____

P.5 SST RESEARCH WORK

Draw a sketch map of Uganda and locate the following features.

a) Lake Victoria
b) Lake Kyoga
c) Lake George
d) Lake Edward
e) Lake Albert
f) Western arm of a rift valley

Use local materials like, seeds, soft boards, glue, bark cloth, papers, etc

SST PAPER ONE

1. What is the direction of Uganda from Kenya?

_____

2. Mention the service provided by dogs at home.

_____

3. State the best way of controlling soil erosion in the school compound.

_____

4. In which geographical region is Uganda located?

_____

5. Write in full: UNMA

_____

6. Name any one product got from crude oil.

_____

7. How is Lake Vitoria similar to Lake Kwania in terms of formation?

_____

8. Why is there snow on top of mountain Rwenzori?

_____

9. State the main reason for the coming of European explorers to Uganda.

_____

10. Why is Uganda regarded as a landlocked country?

_____

11. Give any one reason why people clear swamps in Uganda today.

_____

12. Of what formation is Mt. Elgon in Uganda?

_____

13. Why is Lake Katwe called a crater lake?

_____

14. Give one reason why people are advised to wash their hands every after visiting the toilet.

_____

15. Who was the first king of Buganda according to traditions of the kingdom?

_____

16. What is migration?

_____

_____

17. Give another name for the term tableland in relation to the physical features of Uganda.

_____

18. Give any one problem faced by coffee growers in Uganda.

_____

19. Why should Uganda promote good relationship with her neighbours?

_____

20. State why Kotido is hotter than Kabale.

_____

21. Who was the first British governor of the equatorial province?

_____

22. Name any one Island district in Uganda.

_____

23. Mention the cheapest method of preserving fish in Uganda.

_____

24. Which type of climate is described as hot and dry?

_____

25. Mention the country bordered by Uganda to the north.

_____

26. Define the term Escarpments.

_____

_____

27. Why are donkeys considered to be the best animals to provide transport in the mountainous areas of Uganda?

_____

_____

28. Name the mineral which was discovered on the shores of Lake Albert.

_____

29. Give any one type of tree species found in Mabira forest.

_____

30. What is subsistence farming?

_____

_____

31. Name the type of coffee grown in the central region of Uganda.

_____

32. Identify any one pastoral tribe found in Uganda.

_____

33. Mention the discovery of earlyman which helped him to live a settled life.

_____

34. Give any one problem facing lakes and rivers in Uganda.

_____

For questions 35-40, answer either Christianity or Islam but not both in a number.

35. Either: Name the angel of God who brought Good news to Virgin Mary.

_____

Or: Name any one angel in Islam.

_____

36. Either: Identify any one person who showed great faith in the Bible.

_____

Or: Name the fasting period in Islam.

_____

37. Either: Identify the first book in the Holy Bible.

_____

Or: Mention the Holy book for Muslims.

_____

38. Either: Who led the Israelites out of slavery in Egypt?

_____

Or: Name the last prophet in Islam.

_____

39. Either: How many days did God take to create the universe?

_____

Or: For how long did Allah take to create the universe?

_____

40. Either: Give any one reason why Christians pray to God.

_____

Or: State why Muslims pray to Allah.

_____

SECTION B

41. a) What is a landlocked country?

_____

_____

b) Mention any two problems faced by landlocked countries.

i) _____

ii) _____

c) Suggest any one effect of smuggling to a country like Uganda.

_____

42. a) State any one aspects of weather.

i. _____

ii. _____

iii. _____

b) Give any two aspects of wind studied and recorded at a weather station.

i) _____

ii) _____

c) Mention any one delicate weather instrument kept in the Stevenson screen. _____

43. a) What is plantation farming?

_____

_____

b) Mention any three plantation crops grown in Uganda.

i) _____

ii) _____

iii) _____

44. a) Why is fishing regarded as an economic activity?

_____

b) State any three ways of preserving fish in Uganda.

i) _____

ii) _____

iii) _____

45. a) Give any three characteristics of trees that grow in Mabira forest.

i. _____

ii. _____

iii. _____

b) State why trees in tropical rain forests grow tall.

_____

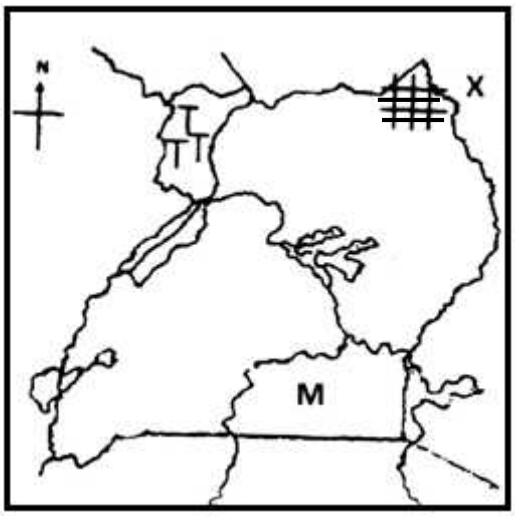

Study the map of Uganda below and answer the questions about it.

46. a) Name the country marked X.

_____

b) Mention any one economic activity carried out in the shaded area ++ .

_____

c) Which cash crop is grown on a large scale in the area marked TTT?

_____

d) State any one similarity between the lakes marked C and M

_____

47. a) Name the major line of Latitude marked 0° on the globe.

_____

b) Mention two features in Uganda crossed by the above imaginary line.

i) _____

ii) _____

c) What name is given to the distance of a place North or South of the Equator in degrees?

_____

48.

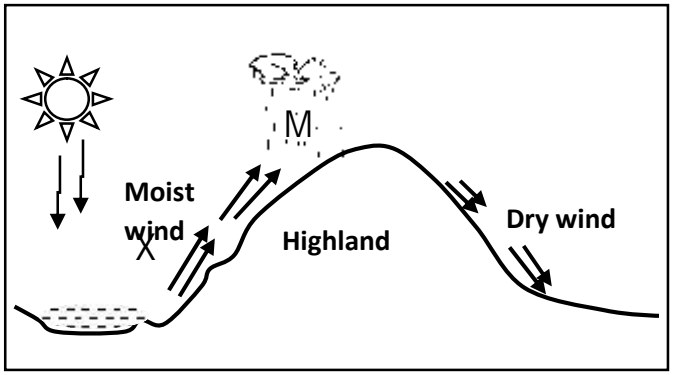

Study the diagram below and answer the following questions.

a) Name the type of rainfall received in the area shown above.

_____

b) Mention the processes marked;

X _____ M _____

c) Use letter V to show a lee-ward side on the diagram shown above.

_____

49. a) Mention the major two aspects of climate.

i. _____

ii. _____

b) List down any two human activities that can affect climate negatively.

i) _____

ii) _____

50. a) What is wildlife?

_____

b) Mention any three problems faced by game parks in Uganda.

i) _____

ii) _____

iii) _____

51. a) Name any two volcanic mountains found in Uganda.

i. _____

ii. _____

b) State any two dangers caused by mountains in Uganda.

i) _____

ii) _____

52. a) Write down any two factors that forced the Bantu to settle in the interlacustrine region.

i. _____

ii. _____

b) State any two problems faced by early migrants in E. Africa.

i) _____

ii) _____

For questions 53-55, answer either Christianity or Islam but not both in a number.

53. Either: a) State any two qualities of a good Christian.

i) _____

ii) _____

b) Give any two ways a good Christian can care for others.

i) _____

ii) _____

Or: a) State any two qualities of a good Muslim.

i) _____

ii) _____

b) Suggest any two ways a good Muslim can help those in need.

i) _____

ii) _____

54. Either: a) Give the meaning of the following words;

i) Gospel

_____

ii) Church

_____

b) In which part of the Bible do we find the books below:-

i) Gospel books ?

_____

ii) Exodus ?

_____

Or:

a) Give two conditions a Muslim should fulfill before performing a prayer.

i. _____

ii. _____

b) State the meaning of the following Islamic words;

i) Salat

_____

ii) Wudhu

_____

55. Either:

a) Name the first creation of God.

_____

b) Why did God create Adam?

_____

c) From which material did God create Adam?

_____

d) Where did God place man after creation?

_____

Or:

a) Name the first creation of Allah.

_____

b) Why did Allah create Adam?

_____

c) From which material did Allah create Adam?

_____

d) Where did Allah place man after creation?

_____

SST PAPER TWO

1. Mention any one symbol of a school.

_____

2. Name the family where adopted children are looked after.

_____

3. State one reason why corruption is dangerous in a country like Uganda.

_____

4. Under which ethnic group do Batooro belong?

_____

5. Give any one process in rain formation.

_____

6. State any one way children's rights are promoted in your community.

_____

7. Suggest why rainfall is measured in millimetres.

_____

8. Who is the current traditional leader of Buganda kingdom?

_____

9. Name the type of natural vegetation found in Karamoja sub region of Uganda.

_____

10. Which other name is given to relief rainfall as received in the highland areas of Uganda?

_____

11. State any one reason why a dispensary is useful to the community.

_____

12. Which temperate crop is grown in Kapchorwa district on a large scale?

_____

13. Give any one reason why people in villages burn dry banana leaves in their pit latrines.

_____

14. Apart from a zebra crossing, give any other point pedestrians can use to cross busy roads.

_____

15. Why is Kalangala called an island district?

_____

16. State one role played by NIRA in Uganda.

_____

17. Name the natural forest famous for keeping mountain gorillas in Uganda.

_____

18. How is a Stevenson screen important at a weather station?

_____

19. Name any one fibre crop grown in Uganda.

_____

20. What is a sea port?

_____

21. Identify any one cause of land degradation in Uganda.

_____

22. How can good Hotels promote tourism in Uganda?

_____

23. Which type of natural vegetation can disrupt the establishment of game parks in a given area?

_____

24. Name Uganda's national currency.

_____

25. Apart from a bolas, mention one other tool earlyman used in hunting.

_____

26. Write UWEC in full.

_____

27. Suggest any one cause of urban-rural migration.

_____

28. Why is the equator an important imaginary line of latitude?

_____

29. Give one example of a relief feature found in Uganda.

_____

30. Identify any one bad fishing practice among fishermen in Uganda today.

_____

31. Mention any one example of a social service centre in our community.

_____

32. Give one product got from palm oil grown in Kalangala district.

_____

33. What are seasonal rivers?

_____

34. Name the element that helps to control overcrowding of information on a map.

_____

35. Why do the people of Kigezi terrace their land?

_____

36. Give any one importance of transport to the development of a given country.

_____

37. State any one economic value of culture to Uganda.

_____

For questions 38-40, answer either Christianity or Islam but not both in a number.

38. **Either:** According to you, who is a Christian?

_____

Or: Who is a Muslim?

_____

39. **Either:** For how long did the floods take place according to the Bible in relation to Noah's time?

_____

Or: Which factor makes prophet Nuhu famous in the history of Islam?

_____

40. **Either:** Mention the event that marks the beginning of the lent season among Christians?

_____

Or: What event marks the beginning of the Islamic calendar.

_____

SECTION B

41. a) What is a forest?

_____

b) Give any two reasons why the government of Uganda encourages the practice of planting more trees country wide.

i) _____

ii) _____

c) Which body is responsible for the conservation of public forests reserves in Uganda?

_____

42. a) Name the highest peak of Mt. Rwenzori.

_____

b) Which kind of roads are advised to be constructed in mountainous areas to ease transportation ?

_____

c) Give any two importance of mountains in Uganda.

i) _____

ii) _____

43. a) Mention any two examples of minerals mined in Uganda.

i) _____

ii) _____

b) State any one problem affecting the mining industry of Uganda.

_____

c) Name any one type of mining carried out in Uganda.

_____

44. a) Identify the type climate experienced in the following areas of Uganda.

i) Around Lake Victoria

_____

ii) Karamoja sub region.

_____

b) How does altitude affect climate?

_____

c) Which one state of weather may require one to use an umbrella?

_____

45. a)

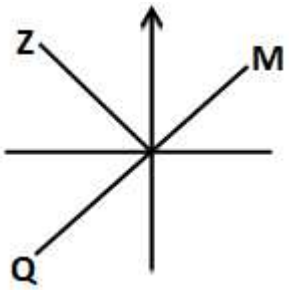

Complete the compass direction below;

i) M _____

ii) Q _____

iii) Z _____

b) How are directions measured?

_____

46.

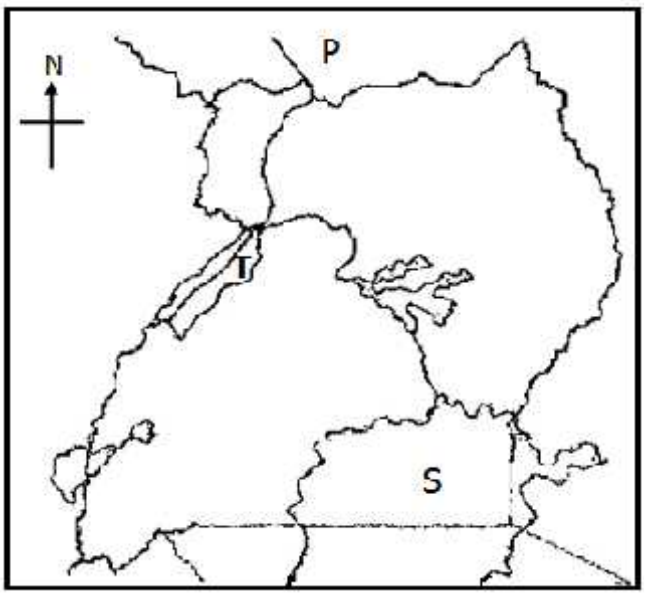

Study the map of Uganda and answer the following questions.

a) Identify Uganda's neighbour marked P.

_____

b) Which important mineral was discovery around Lake marked T?

_____

c) Use letter Z to show the location of Bwindi National Game Park on the map.

d) Mention any one inland port located along the Lake marked S.

_____

47. Match list A with B correctly.

A		B
L. Kyoga	-	lava dammed lake
L. Victoria	-	largest fresh water lake in Uganda
L. Bunyonyi	-	most swampy lake in Uganda
L. Katwe	-	crater lake

i. L. Kyoga _____

ii. L. Victoria _____

iii. L. Bunyonyi _____

iv. L. Katwe _____

48. a) Mention any two examples responsibilities of children at home.

i) _____

ii) _____

b) Give any two ways children's rights can be promoted in Uganda.

i) _____

ii) _____

49. a) What is communication?

_____

_____

b) Mention any two examples of government news papers printed and issued in Uganda today.

i) _____

ii) _____

c) How are newspapers useful to traders in Uganda?

_____

50. a) Mention any two examples of social activities carried out in our communities.

i. _____

ii. _____

b) State any two importance of social activities among people.

i) _____

ii) _____

For questions 51-55, answer either Christianity or Islam but not both in a number.

51. Either:

a) Mention any one book in each part of the Bible below;

i) New Testament

_____

ii) Old Testament

_____

b) What is a Testament?

_____

_____

c) What term is used to refer to the first four books found in the new testament?

_____

Or:

a) Mention any two sources of Islamic laws.

i) _____

ii) _____

b) Define the term Hadith as used in Islam.

_____

c) Give one reason why Hadiths are important to Muslims.

_____

52. Either:

a) Where did Moses receive the Ten Commandments?

_____

b) State did God sent Moses to Egypt.

_____

c) Give any two punishments God sent to Pharaoh and his people.

i) _____

ii) _____

Or:

a) Mention the place where Prophet Muhammad received the first divine message from Allah.

_____

b) Why did Allah send Prophet Muhammad to the above place?

_____

c) Give any two ways in which Meccan pagans mistreated Prophet Muhammad.

i) _____

ii) _____

53. Either:

a) What promise did Jesus make to His apostles?

_____

b) What special event took place on the day of the Pentecost?

_____

c) How were the Apostles able to carry out the work of spreading the Gospel?

i) _____

ii) _____

Or:

a) Which group of people will be a warded with:-

i) Paradise ?

_____

ii) Hell ?

_____

b) Suggest any two causes of sin among Muslims today.

i) _____

ii) _____

54. Either:

a) Who is a martyr?

_____

_____

b) Mention any two examples of Ugandan martyrs.

i) _____

ii) _____

c) Give any one lesson learnt from the acts of the Uganda martyrs.

_____

Or:

a) Who is a martyr?

_____

_____

b) Mention the first martyr in the Islamic history.

_____

c) State any two ways Muslims show their faith in Allah.

i. _____

ii. _____

55. Either

a) Give any two reasons why the Jews were against Jesus.

i) _____

ii) _____

b) State why the following places are remembered by Christians;

i) Canaan

_____

ii) Jerusalem

_____

Or:

a) Give any two reasons why Muslims visit Mecca.

i) _____

ii) _____

b) State any two reasons why Muslims fast.

i) _____

ii) _____

SCIENCE PAPER TWO

1. Name any one example of an exotic breed of chicken.

_____

2. Give one reason why a dog is regarded as a living -thing.

_____

3. In which way is burning similar to rusting?

_____

4. Musa lost his molars. What problem is he likely to have while eating?

_____

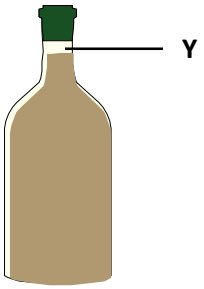

The diagram below is of a sealed soda bottle. Use it to answer questions 5 and 6.

Why was the space labelled Y left in the bottle?

_____

5. Name the gas which bubbles out when the bottle is opened.

_____

6. Why is a person who is suffering from diarrhea given oral rehydration salt solution?

_____

7. State one method of avoiding dental caries or tooth decays.

_____

8. How does a chameleon protect itself against enemies?

_____

9. What is digestion?

_____

_____

10. Give one use of a flower to man.

_____

11. Name any one type of clouds.

_____

12. Identify one way of improving soil fertility.

_____

13. Mention one way the sun is useful to a crop farmer.

_____

14. If the mass of an object is 100gm with the volume of $25cm^3$. Find its density.

_____

15. What method is used to measure the volume of irregular objects?

_____

16. In the space provided below, draw a garden tool used for transplanting.

17. Mention any one object that sinks in water.

_____

18. Write one way of caring for internal body organs.

_____

19. Why are termites regarded as social insects?

_____

20. What gas is needed for burning to take place?

_____

21. Name the immunisable disease prevented when one is immunized with the MMR vaccine.

_____

22. Which gas is commonly used in fire extinguisher?

_____

23. Give any one system of keeping poultry used in your locality.

_____

24. Why is it dangerous to place an apiary in a school community?

_____

25. Name one play material made from sisal.

_____

26. Write the force that pulls objects downwards when thrown in space.

_____

27. List down any one source of food in the environment.

_____

28. Explain how water can be made suitable for drinking.

_____

29. Why is distilled water not recommended for drinking?

_____

_____

30. What name is given to the larvae of bees?

_____

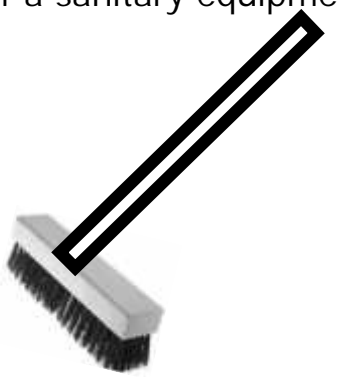

Below is a diagram of a sanitary equipment. Study and use it to answer question 31.

31. Give the use of the equipment above?

_____

32. Mention any one good eating habit you know.

_____

33. In which way do mosquitoes spread malaria?

_____

34. State one role played by saliva during digestion.

_____

35. Give one reason why farmers include calcium in the poultry feeds.

_____

36. Mention any one way of saving wood fuel at home.

_____

37. Write any one way of preventing food contamination at home.

_____

38. Give one example of a plant that grows well in swamps.

_____

39. Name one item used to harvest rain water.

_____

40. Name the type of soil with the highest capillarity.

_____

SECTION B

41. a) What name is given to;

i) solid water _____

ii) gaseous water? _____

b) Give any two uses of water to people.

i) _____

ii) _____

42.

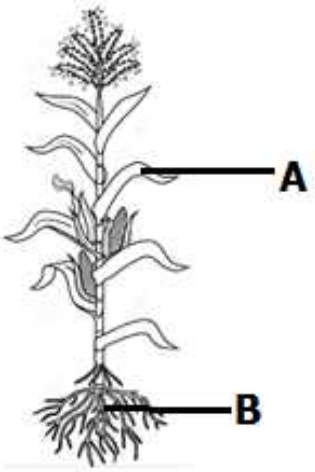

Below is a diagram showing a plant. Use it to answer the questions that follow.

a) Name the parts labelled A and B.

i) A: _____ B: _____

b) How is part B useful to the above plant?

_____

c) Name the leaf venation in the plant shown above.

_____

43. a) Mention any two ways of promoting personal hygiene.

i) _____

ii) _____

b) Write two dangers of poor personal hygiene to an individual.

i) _____

ii) _____

44. a) Name the part of air used in;

i) Rusting

_____

ii) germination

_____

iii) photosynthesis

_____

iv) respiration

_____

45. Match the plants in list A to their food storage parts in list B.

List A	List B
Onion	Roots
Sugarcane	fruit
Cassava	fleshy leaves
Banana	upright stem

i. Onion _____
ii. Sugarcane _____
iii. Cassava _____
iv. Banana _____

46. a) What is meant by the term poultry keeping?

_____

_____

b) Name the type of chicken that are purposely kept for;

i) egg production

_____

ii) meat production

_____

c) Why is deep litter system of keeping poultry most suitable for commercial purposes?

_____

47. a) State any one role of enzymes in the body.

_____

b) Mention any one condition under which enzymes work.

_____

c) Write down any two characteristics of enzymes.

i) _____

ii) _____

48. a) In which season is harvesting of ready crops done?

_____

b) Give the season why harvesting is done in the season mentioned in 48 (a) above.

_____

c) Name two storage facilities for harvested crops in homes.

i) _____ (ii) _____

49. a) Mention any two examples of accidents that affect the skin.

i)_____ ii) _____

b) Give two reasons for giving First Aid.

i)_____

ii) _____

50. a) Name the force that enables objects to float on water.

_____

b) Write the force which is termed as to be a nuisance force.

_____

c) Mention any two instruments used for measuring mass and weight.

i) _____

ii) _____

51. a) Give the meaning of the term "soil erosion"

_____

b) Name one type of soil erosion.

_____

c) State one cause of soil erosion.

_____

d) Write one method of controlling soil erosion in hilly areas.

_____

52. a) What is swarming?

_____

_____

b) Give two reasons for absconding of bees in a hive.

i) _____

ii) _____

c) How can a bee farmer prevent bees from swarming?

_____

53. a) What is farrowing?

_____

b) What do we call;

i) female pig

_____

ii) a male pig

_____

c) Mention any one system of keeping pigs commonly used in Uganda today.

_____

54. a) How do the following animals move from one place to another?

i) snake_____

ii) frog _____

b) Give two reasons why animals move from place to place.

i) _____

ii) _____

55. Complete the table below correctly.

Part of the digestive system	Digestive juice produced
Salivary glands	_____
_____	Gastric juice
liver	_____
_____	Pancreatic juice

P.5 MATHEMATICS SET TWO

1.	Workout 2 X 4	2.	Shade X-Y 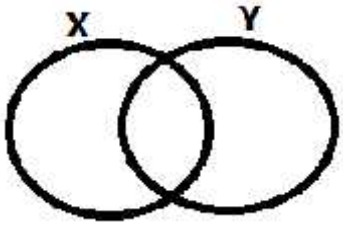
3.	What is 4 hundreds + 8 tens ?	4.	Write 2020 in words.
5.	Workout the perimeter of the figure below. 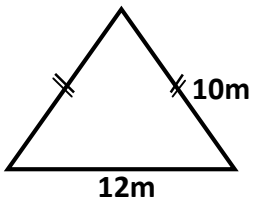	6.	Workout: $\frac{2}{3} + \frac{1}{4}$
7.	Round off 4763 to the nearest hundreds.	8.	Given that n(P) = 3, how many subsets are in set P.

9.	Workout : 3 – 4= _____ (finite5)	10.	Shade A – B 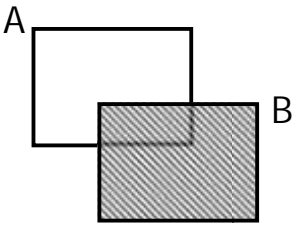
11.	Find the size of angle x. 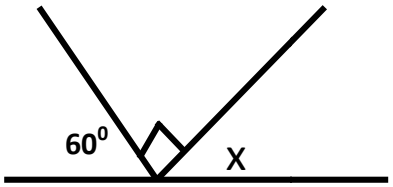 	12.	If 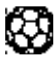 represents 10 balls, draw balls to represent 40 balls.
13.	Write the mathematical statement shown on the numberline below. 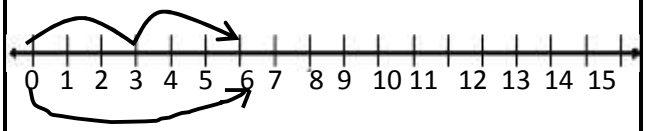 _____	14.	Complete the sequence below; 1, 4, 9, 16, _____
15.	Collect like terms; 7y – 8m+y+10m	16.	Write ten and nine hundredths in figures.

17.	Najjuma collected 256 eggs from her farm in the morning and sold 240 eggs. She later collected 180 eggs in the afternoon. How many eggs does she have now?	18.	List the first 6 multiples of 6.
19.	The price of a chair at the workshop is sh. 30,000. How much money can one pay to buy 5 chairs?	20.	Draw a square.

21. SECTION B

Given that set P={1, 2, 3, 4},set PnQ ={1, 3, 4} and PuQ = {1, 3, 4, 6, 8, 10}

a) List all elements of set Q.

b)

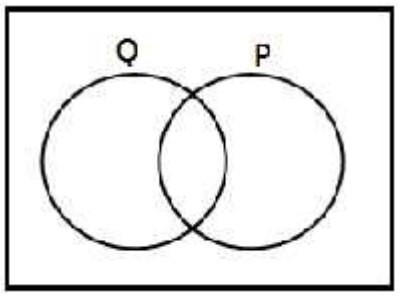

Show all elements of set P and Q on the Venn diagram below.

c) Find Q – P

22. In a class of 88 pupils, $\frac{3}{4}$ are boys and the rest are girls.

a) What fraction are girls?

b) Find the number of boys in the class.

c) How many more boys than girls are in the class?

23.

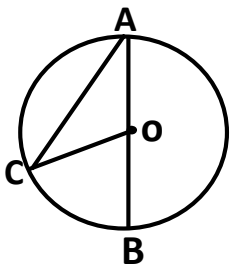

Study the figure below and use it to answer questions that follow.

a) Name point "O"

_____

a) Name line marked;

i) A O _____

ii) AB _____

iii) CA _____

iv) OC _____

b) If line $\overline{AB}$ = 10cm, find the length of line $\overline{OC}$

24. Study and complete the magic square below.

8	3	x
t	5	9
z	n	2

a) What is the magic sum

b) Find the value of;

i) x

ii) t

iii) n

iv) z

25. a) Convert 120 minutes to hours.

b) A motorist drove from Kampala to Masaka at a speed of 60km/hr for 2 hours. How far is Masaka from Kampala?

26.

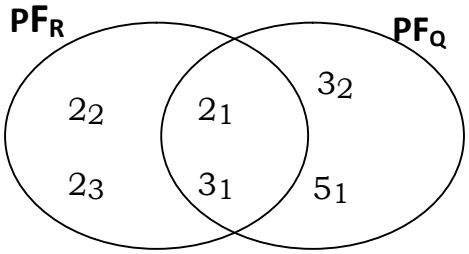

Use the figure below to answer questions that follow.

26 a) Workout the value of R.

b) Workout the value of Q

c) Calculate the LCM of R and Q

d) Find the GCF of R and Q

27. Complete the table below.

M	2	3	_____	9	_____
Cm	200	___	500	_____	9500

28. i) A hand has 5 fingers.

a) How many hands and fingers are needed to count 19?

b) What is the base 5 numeral for 19_{ten}?

	ii) The abacus below is in base 5. Show the place values of each stick rod and write down the number. 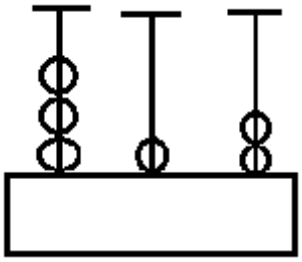
29.	Given the digits 2, 0 and 9. a) Form all the three digit numerals using above digits. b) Find the sum of the highest and the lowest numerals formed. c) Expand the highest numeral formed using values.
30.	There are 720 men and 1,236 women in a village. a) How many more women than men are in the village? b) If each man was given 2kgs of sugar. How much sugar was served altogether?

c) Divide the number of men by 5.

31. a) List all the factors of 72.

b) Which numbers from 20 to 50 have more than two factors?

c) Write down all common multiples of 2 and 3 between 0 and 30.

32. Complete the base five table below.

+	0	1	2	3	4
0	0				
1			2		4
2	0			11	
3		3		14	
4			13	22	